Decimals as fractions

1 Complete the sentences.

a)

0.1	0.1	0.1	0.1	0.1	0.1	0.1	0.1	0.1	0.1

The whole has been divided into ☐ equal parts.

Each part is worth ☐

This is equivalent to ☐

b)

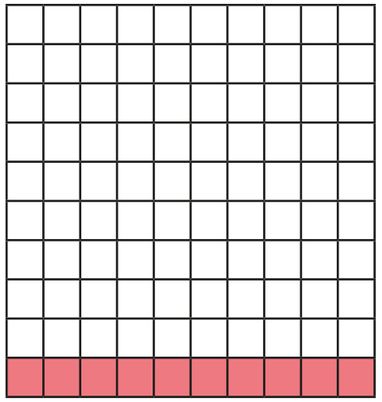

The whole has been divided into ☐ equal parts.

Each part is worth ☐

☐ parts out of ☐ are shaded.

This is equivalent to ☐

2

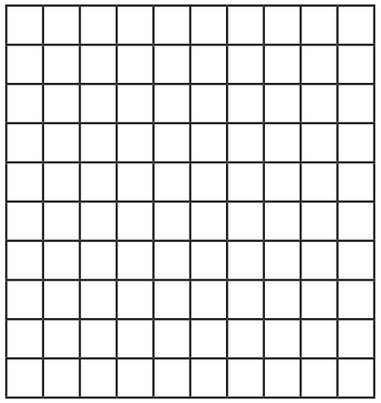

a) Shade 0.17 of the hundred square.

Complete the sentence.

☐ parts out of ☐ are shaded.

Write 0.17 as a fraction.

0.17 = ☐

b)

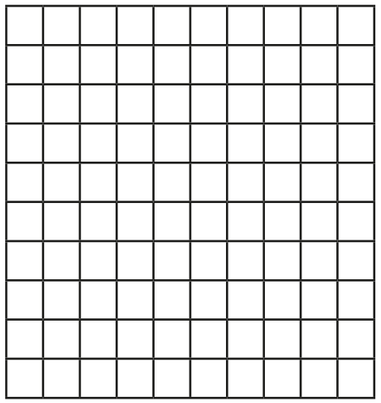

Shade 0.2 of the hundred square.

Complete the sentence.

☐ parts out of ☐ are shaded.

Write 0.2 as a fraction in its simplest form.

0.2 = ☐

© White Rose Maths 2019

3

0.1	0.1	0.1	0.1	0.1	0.1	0.1	0.1	0.1	0.1

0.2	0.2	0.2	0.2	0.2

Use the bar models to fill in the missing numbers.

$0.2 = \frac{\square}{10} = \frac{1}{\square}$

$0.4 = \frac{\square}{10} = \frac{2}{\square}$

$\square = \frac{\square}{10} = \frac{4}{5}$

4 Fill in the missing numbers.

a) $0.54 = \frac{\square}{100} = \frac{\square}{50}$

b) $0.6 = \frac{\square}{10} = \frac{\square}{5}$

c) $0.3 = \frac{\square}{10} = \frac{\square}{100}$

d) $\square = \frac{9}{100}$

e) $\square = \frac{9}{10}$

f) $\frac{21}{50} = \frac{\square}{100} = \square$

5 Use the bar models to fill in the missing numbers.

a)

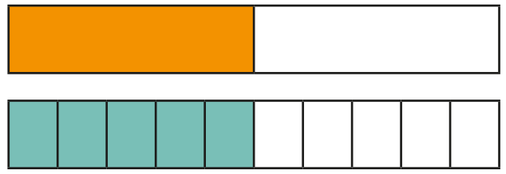

$\frac{1}{2} = \frac{\square}{10} = \square$

b)

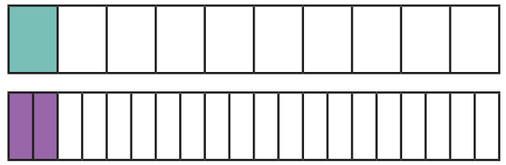

$\square = \frac{\square}{10} = \frac{\square}{20}$

6

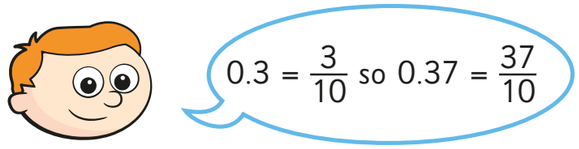

Draw a diagram to show that Ron is wrong.

© White Rose Maths 2019