Maths WB 29.06.20

Today's teaching video available at https://whiterosemaths.com/homelearning/year-4/. Select Summer – Week 10 and lesson 1.

Monday 29th June 2020

LO: Interpreting charts

To start this week, we would like you to practise interpreting charts.

1 The pictogram shows the number of ice creams sold in a shop.

Ice cream flavour	Number of ice creams sold
vanilla	
chocolate	
strawberry	
mint choc	

Key = 2 ice creams

a) How many vanilla ice creams were sold?

b)

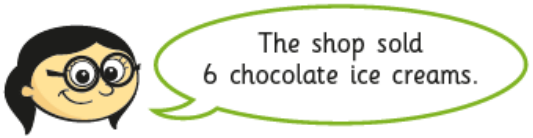

What mistake has Annie made?

c) How many chocolate ice creams were sold?

d) How many strawberry ice creams were sold?

e) Seven mint choc ice creams were sold.
Complete the pictogram to show this.

2

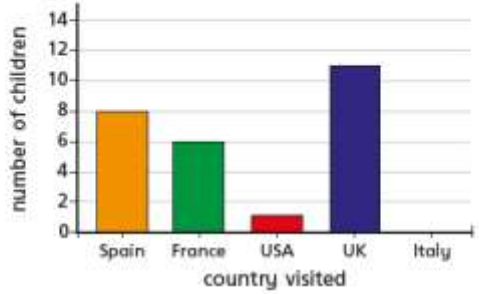

The bar chart shows the number of children who went on holiday to some different countries.

a) Complete the table using the information in the bar chart.

Country	Number of of children visiting
Spain	
France	
USA	
UK	
Italy	

b) Complete the pictogram using the information in the bar chart.

Country	Number of of children visiting
Spain	
France	
USA	
UK	
Italy	

Key = 4 children

© White Rose Maths 2020

3

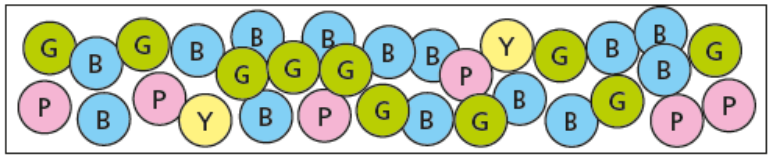

Chart A

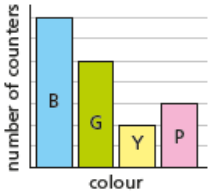

Chart B

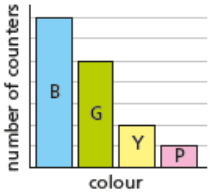

Chart C

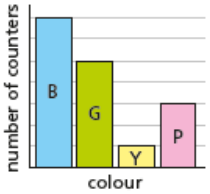

Which chart best represents the picture? _____

Talk to a partner about the reasons for your choice.

4

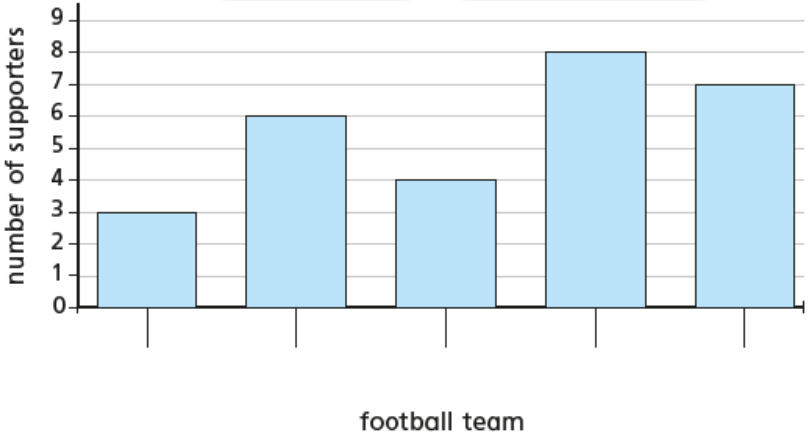

Use the clues to label the bar chart.

- The number of Huddersfield Town supporters is half the number of Halifax Town supporters.
- More people support Halifax Town than support any other team.
- More people support Manchester United than Leeds United.
- There is 1 less supporter of Bradford City than Halifax Town.

Bradford City | Huddersfield Town | Halifax Town | Leeds United | Manchester United

5 Four classes of children were asked what their favourite animals are. Match the tables to the charts.

Class A	
dog	8
cat	2
rabbit	7
snake	12

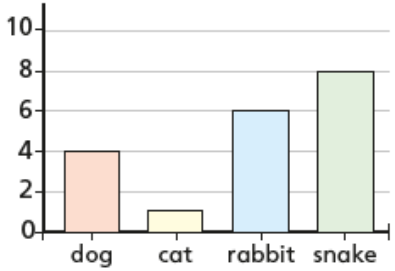

Class B	
dog	4
cat	1
rabbit	3
snake	4

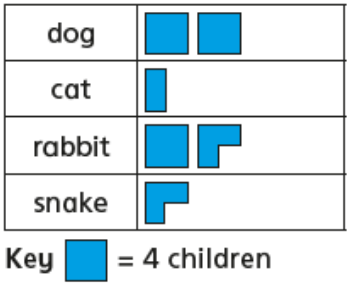

Class C	
dog	4
cat	1
rabbit	6
snake	8

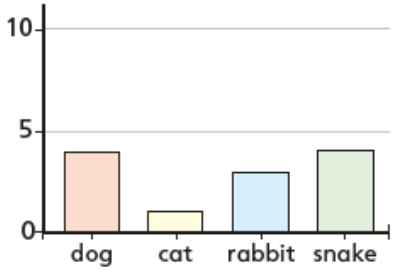

Class D	
dog	8
cat	2
rabbit	7
snake	3

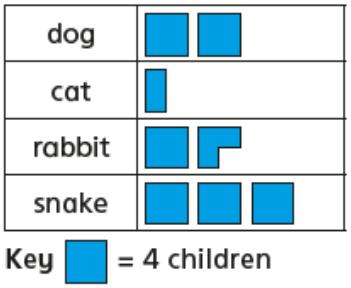

Maths WB 29.06.20

Today's teaching video available at https://whiterosemaths.com/homelearning/year-4/. Select Summer – Week 10 and lesson 2.
Select Summer – Week 8 and the lesson that you are completing. The activity sheet linked to the lesson is the same as the questions in this pack.

Tuesday 30th June 2020

LO: Comparison, sum and difference

To start this week, we would like you to practise

1

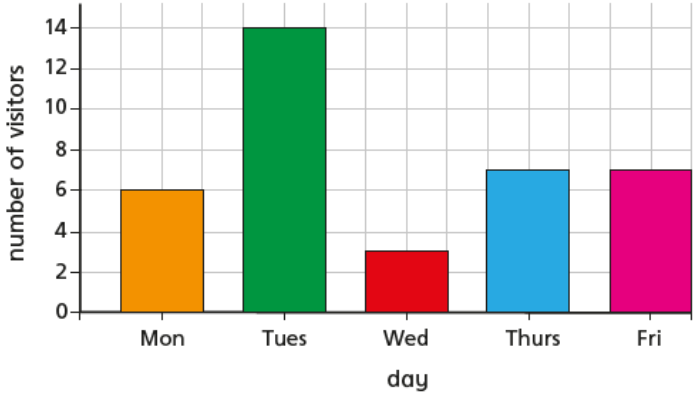

The bar chart shows the number of visitors to a museum in a week.

a) How many more visitors went to the museum on Tuesday than on Wednesday?

b) What is the difference between the number of visitors on Monday and the number of visitors on Friday?

c) What was the total number of visitors for the whole week?

d) If there were 3 times as many visitors on Saturday as there were on Thursday, how many people visited on Saturday?

2

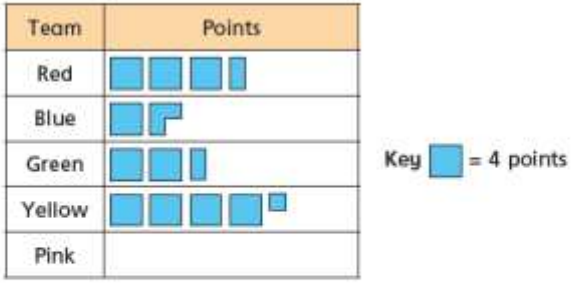

The pictogram shows the points scored in a game by five teams.

a) Write <, > or = to compare the points scored by the teams.

Red ◯ Blue and Green

Red and Blue ◯ Green and Yellow

Red and Green ◯ Yellow and Blue

Blue and Green ◯ Yellow

b) The Pink team scored half the number of points that the Green team scored.

Complete the pictogram for the Pink team.

c)

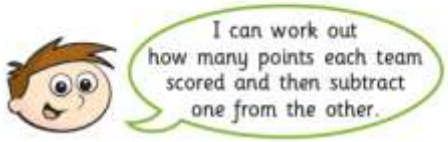

Teddy is working out the difference in points between the Red and Green teams.

Is there another way Teddy could work out the answer?

3 Two children are asked to find out how many hours of sunshine there were altogether.

Country	Number of hours sunshine
Spain	☀☀☀☀☀☀
UK	☀☀☀
Italy	☀☀☀☀☀
Germany	☀☀☀
Iceland	☀

Key ☀ = 3 hours

a)

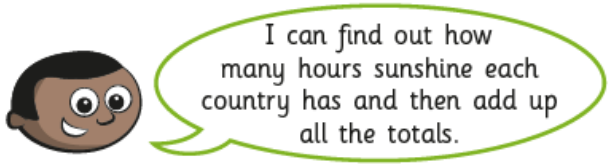

Use Mo's method to calculate the total hours of sunshine.

☐ hours

b)

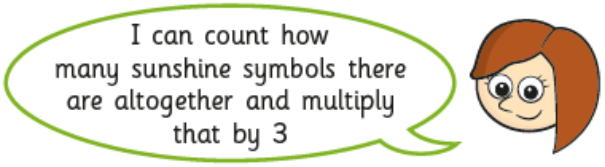

Use Rosie's method to calculate the total hours of sunshine.

☐ hours

Which method is the most efficient?

Will that always be the case?

4 The table shows the number of men and women who watched three different films.

Film	Women	Men	Total
A	364	618	
B	411		895
C	609	255	
Total		1,357	

a) Complete the table.

b) Are these statements true or false?

More women than men watched one of the films. _____

Film B was the most popular. _____

5

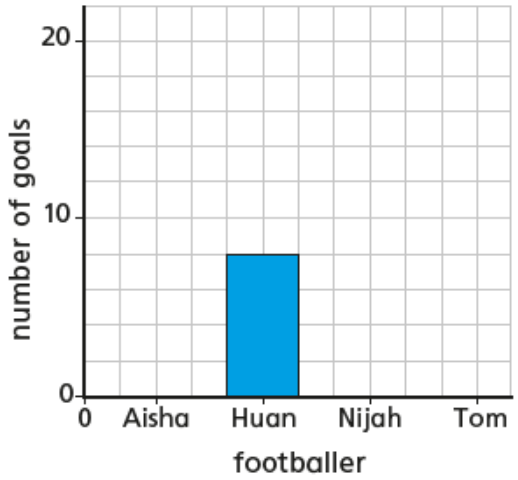

The bar chart represents the number of goals scored by four footballers.

Use the clues to complete the bar chart.

- Tom has scored 13 fewer goals than Aisha.
- Aisha has scored twice as many goals as Huan.
- Huan and Nijah combined have scored a total of 20 goals.

Maths WB 29.06.20

Today's teaching video is available at https://whiterosemaths.com/homelearning/year-4/. Select Summer – Week 10 and lesson 3.

Wednesday 1st July 2020

LO: Introducing line graphs

Today, we would like you to have a go at understanding and interpreting line graphs.

1

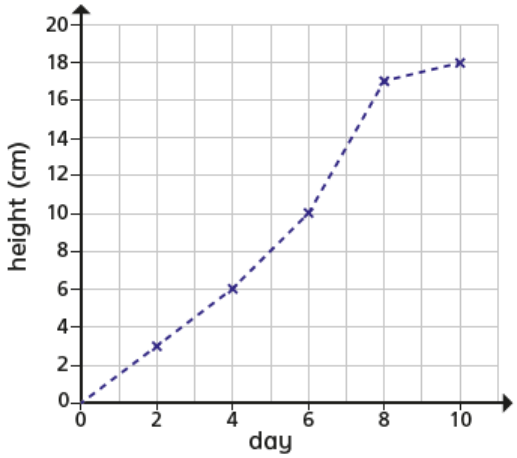

The line graph shows the growth of some cress over 10 days.

a) How tall was the cress on Day 2? ☐ cm

b) On what day did the cress reach 10 cm? day ☐

c) Estimate the height of the cress on Day 5 ☐ cm

d) Estimate when the cress will reach a height of 14 cm.

day ☐

e) Between which two consecutive days did the cress grow the most?

day ☐ and day ☐

2

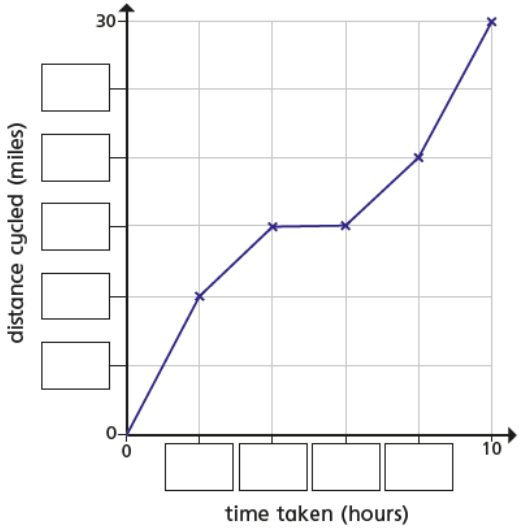

The line graph shows the distance a cyclist travels on a bike ride.

a) Fill in the missing labels.

b) How long did it take the cyclist to travel 10 miles?

☐ hours

c) How far had the cyclist travelled after 4 hours?

☐ miles

d) How far did the cyclist travel in total?

☐ miles

e) How far did the cyclist travel between 4 and 6 hours?

☐ miles

What might have happened during this time?

3 The table shows the temperature outside on Monday.

Time	09:00	10:00	11:00	12:00	13:00	14:00	15:00
Temperature (°C)	14	16	20	26	24	20	18

a)

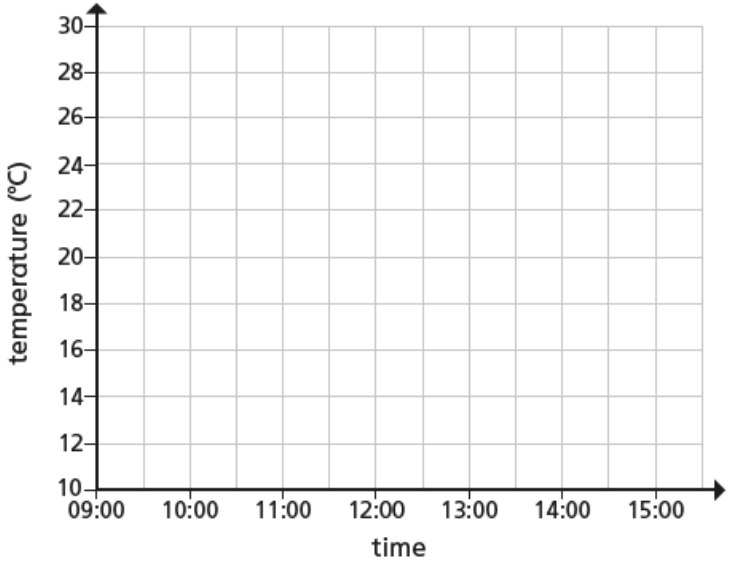

Use the information in the table to complete the line graph.

Key Monday _____ Tuesday _____

b) On Tuesday, the following temperatures were recorded.

Time	09:00	10:00	11:00	12:00	13:00	14:00	15:00
Temperature (°C)	13	16	21	22	22	19	17

Add the new information to your line graph using a different colour and complete the key.

c) At what time was it hotter on Tuesday than on Monday?

4

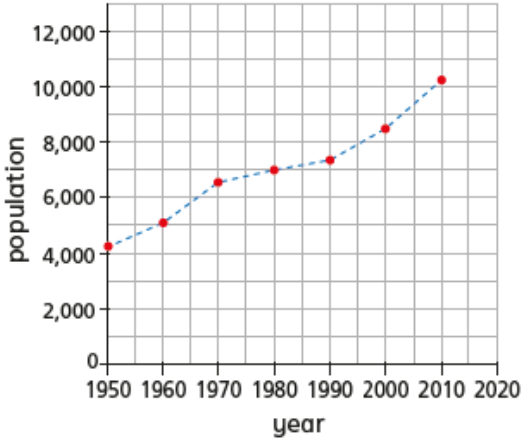

The graph shows the population of a town from 1950 to 2010

a) Circle the correct word to complete the statement.

The population of the town **increased** / **decreased** from 1950 to 2010

b) Estimate the highest recorded population.

c) In what year did the population first reach 7,000?

d) Estimate the population in 1970

e) Estimate the population in 2006

5

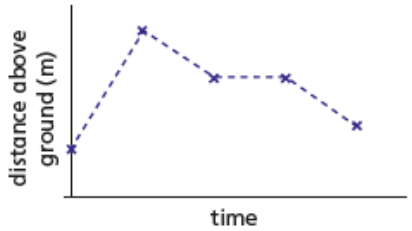

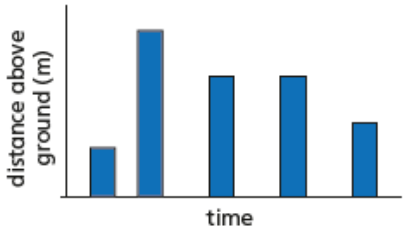

The line graph and bar chart both show the distance above ground of a bird.

Which representation is more appropriate? _____

Maths WB 29.06.20

Today's teaching video is available at https://whiterosemaths.com/homelearning/year-4/. Select Summer – Week 10 and lesson 4.

Thursday 2nd July 2020

LO: Round decimals

Today, we will be continuing our learning from yesterday and doing some more work on interpreting line graphs.

1

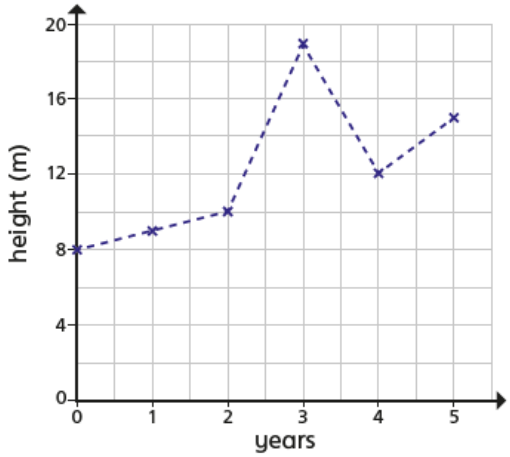

The line graph shows the growth of a tree.

a) What is the difference in height between the start and end of recording? ☐ m

b) How much did the tree grow between the 2nd and 3rd year? ☐ m

c) What happened in year 3? What might have caused this?

d)

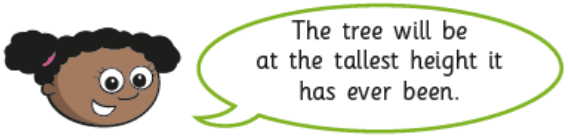

By the 6th year the tree grows to three times the height it was in the 1st year.

Do you agree with Whitney? _____

Explain your answer.

2

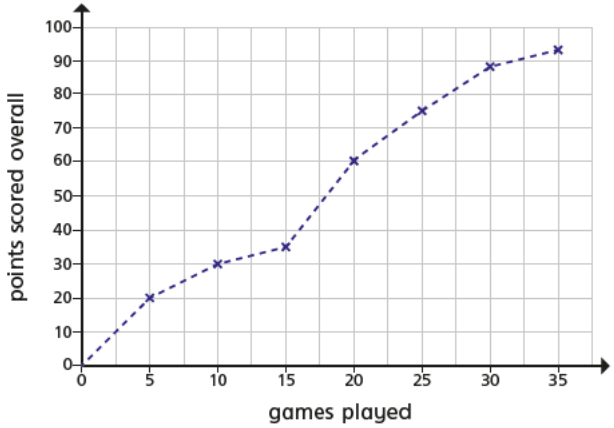

The line graph shows the number of points scored over 35 games.

a) Use the line graph to complete the table.

Games	0	5						
Points	0						88	93

b) How many points were scored between games 10 and 25? ☐

c) Between which games did the points exactly double?

between game ☐ and game ☐

d) Between which games were the least number of points scored?

game ☐ and game ☐

e) Estimate how many games it took to score 50 points. ☐

3

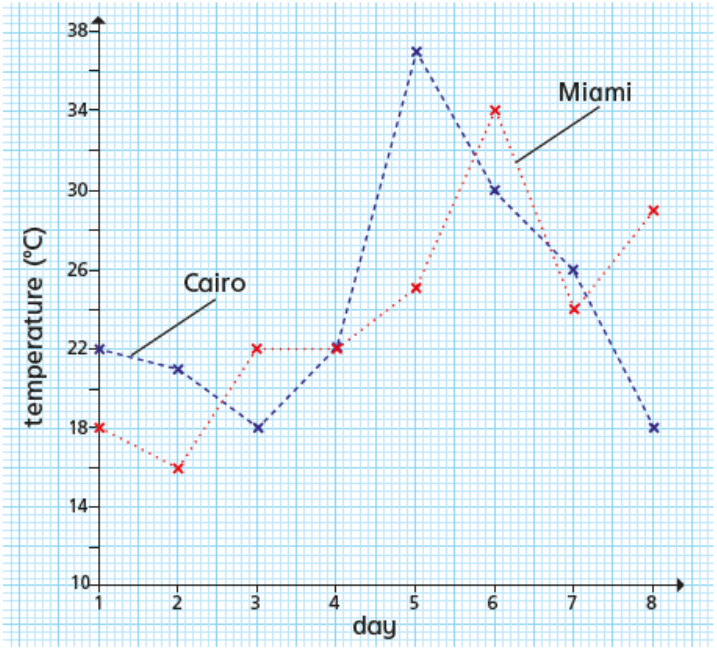

The line graph shows the temperatures in Miami and Cairo over 8 days.

a) On what day was the temperature the same in both cities?

day ☐

b) What is the difference in temperature between the hottest days in both cities? ☐ °C

c) What is the difference between the hottest recorded temperature and the lowest recorded temperature? ☐ °C

d) On which days was it warmer in Cairo than Miami?

_____

e) On what day was there the greatest difference in temperature between the two cities?

day ☐

4

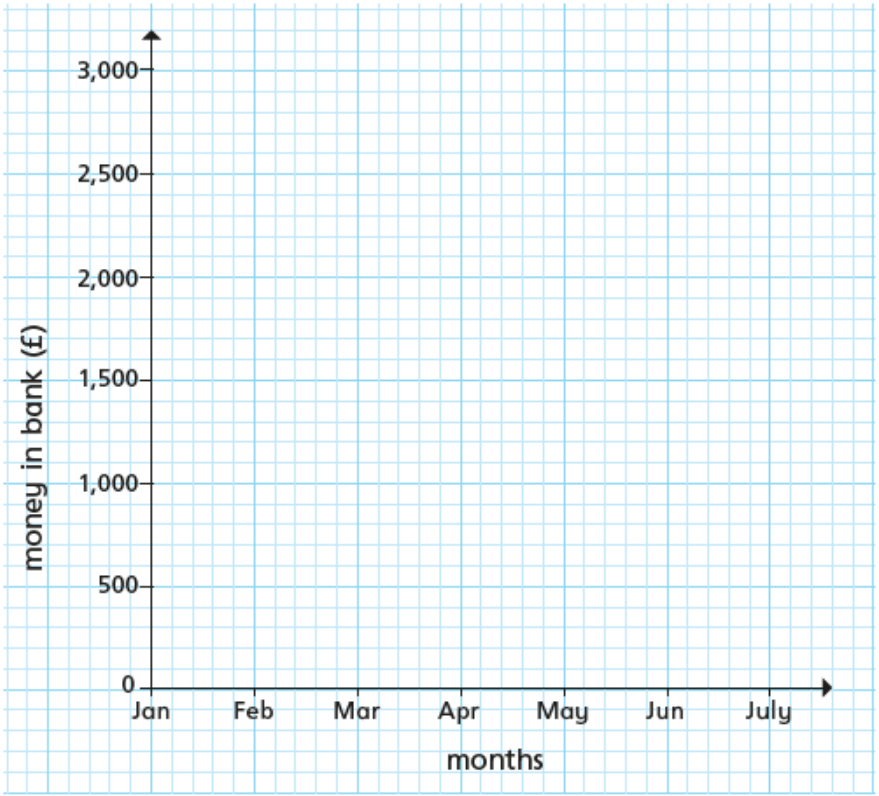

Use the clues to complete the line graph.

- In February there was £2,800 in the bank, which was the largest overall amount.
- May had the lowest amount.
- In March there was half the amount of February.
- In Jan there was £200 more than March.
- The total of March and April combined was £2,600
- The lowest amount was £2,400 less than the highest amount.
- In July and April there was the same amount of money.
- June = Feb – Mar – May

Friday 3rd July 2020

LO: Arithmetic: Today we'd like you to practise some mental arithmetic. You may use the space underneath the questions for your workings out!

1 462 + 100 =

1 mark

2 346 - 300 =

1 mark

3 34 x 7 =

1 mark

4 $\frac{7}{10} + \frac{1}{10} =$

1 mark

5 1972 - 1000 =

1 mark

6 2809 + 2765 =

1 mark

7 11 x 11 =

1 mark

8 387 x 9 =

1 mark

9 $\frac{6}{11} - \frac{4}{11} =$

1 mark

10 5.09 + 0.02 =

1 mark

11 45 ÷ 10 =

1 mark

12 1.02 + 1.2 =

1 mark