Write the length of each line in centimetres and millimetres.

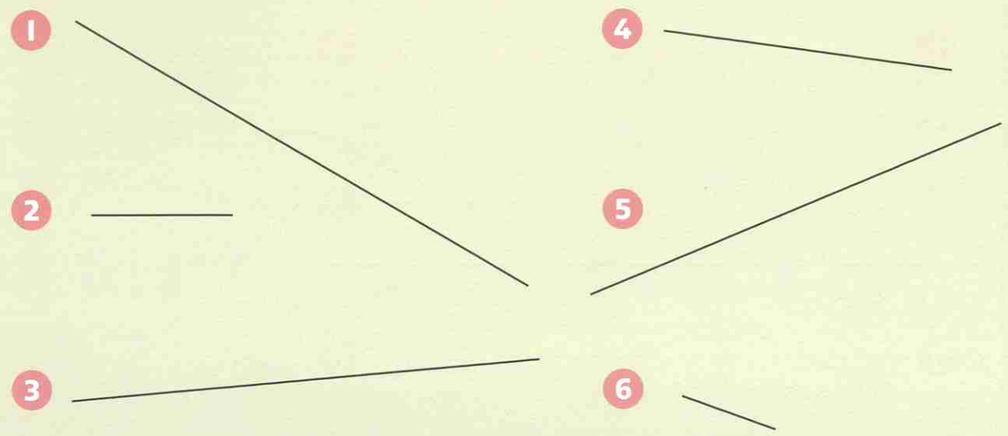

Write the lengths of all the sides of each shape in centimetres and millimetres.

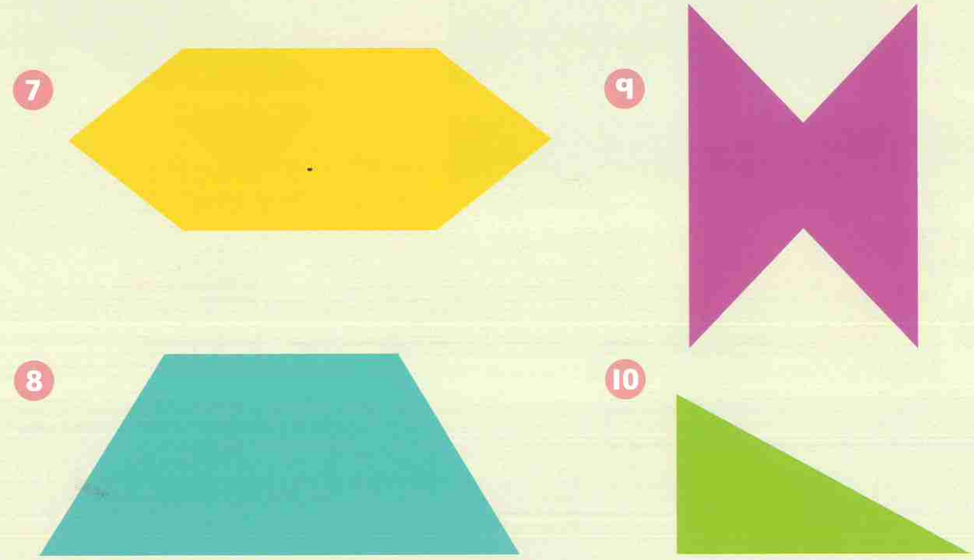

I am confident with measuring to the nearest millimetre.

Draw lines of the following lengths.

1. 5 cm
2. 9 cm
3. 12 cm
4. 3 cm 4 mm
5. $6\frac{1}{2}$ cm
6. $7\frac{1}{2}$ cm
7. 5 cm 8 mm
8. 4 mm
9. $\frac{1}{2}$ cm
10. 1 cm 9 mm

How much longer is the red worm than the blue worm in each pair?

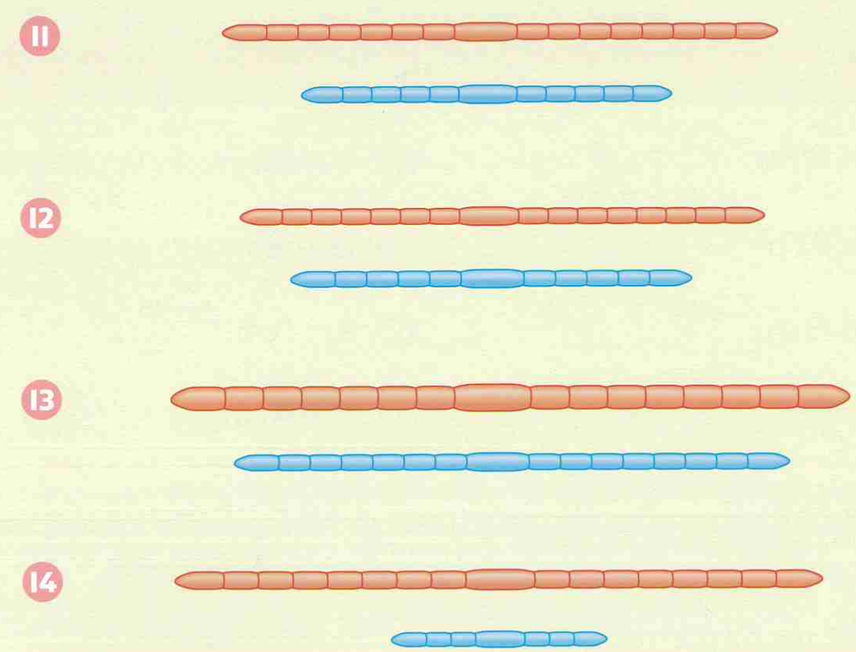

I am confident with drawing and measuring lines to the nearest millimetre.