1 Write in the missing digits.

4	☐	4	+	3	8	☐	=	8	5	1

1 mark

2

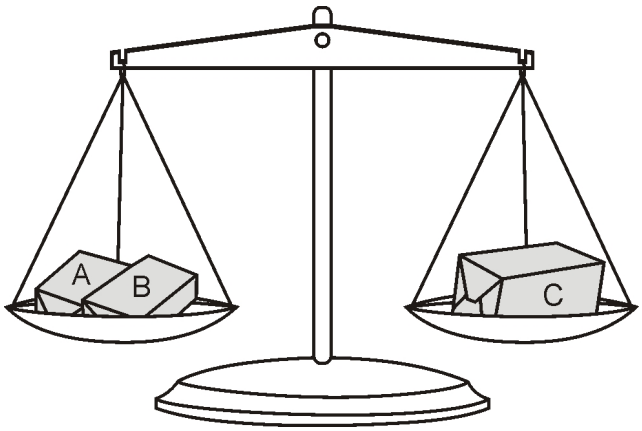

Amir has three parcels.

Parcels A and B together weigh the same as parcel C.

The three parcels weigh 800 grams altogether.

Parcel A weighs 250g.

How much does parcel B weigh?

Show your **working**. You may get a mark.

g

2 marks

3 Nadia is working with **whole** numbers.

She says,

'If you add a two-digit number to a two digit number you cannot get a four-digit number'.

Is she correct? Circle Yes or No. **Yes / No**

Explain why.

.....

.....

.....

1 mark

4

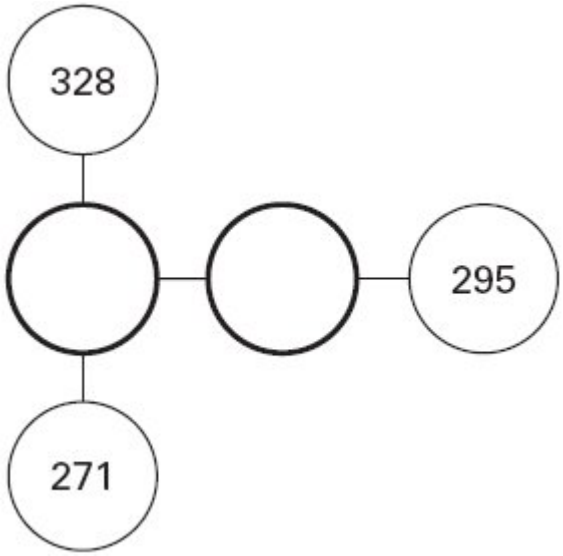

The three numbers on **each line** add up to **763**

Write in the missing numbers.

1 mark

5 Liam has two different sizes of rectangle.

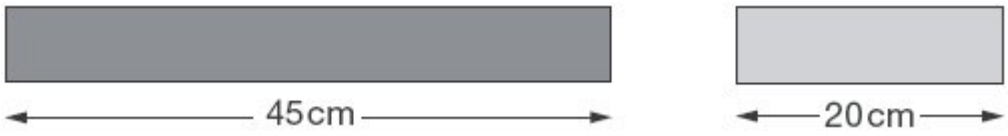

He makes this pattern with them.

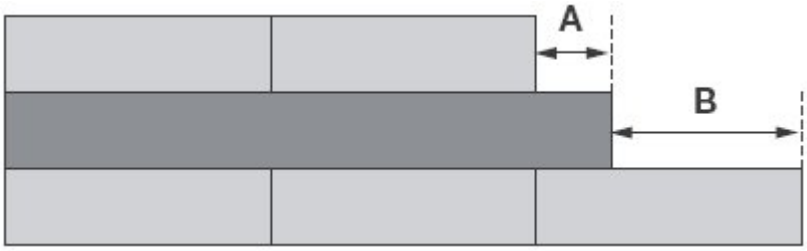

Not actual size

Calculate the lengths of **A** and **B**.

A = _____ cm

1 mark

B = _____ cm

1 mark

6 3054 − 817 − 44 =

1 mark

7 Write in what the missing numbers could be.

170 + ☐ = 220 − ☐

1 mark

8

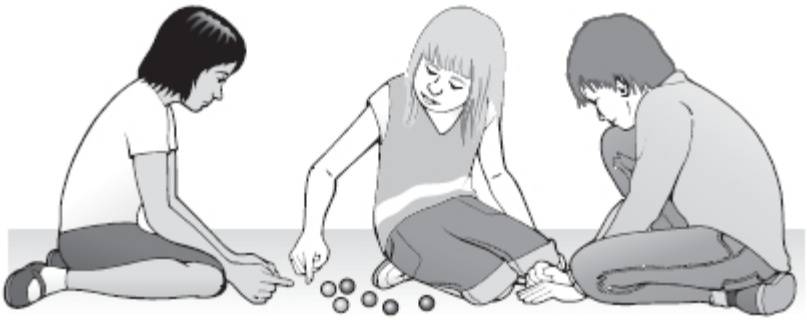

Mina has **5 more** marbles than Kirsty.

Kirsty has **2 more** marbles than Seb.

Altogether they have **30** marbles.

How many marbles does each child have?

Show your method

Mina

Kirsty

Seb

2 marks

9

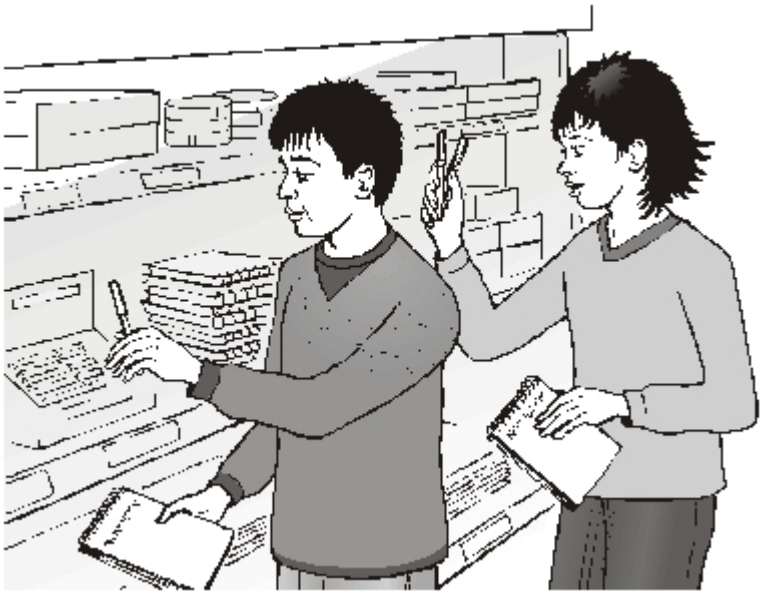

A shop sells notebooks and pens.

Hassan bought **a notebook** and **a pen**.

He paid **£1.10**

Kate bought **a notebook** and **2 pens**.

She paid **£1.45**

Calculate the cost of **a notebook**.

Show your method

2 marks