Metric units

1 How long is each line?

Give your answer in both centimetres and millimetres.

a)

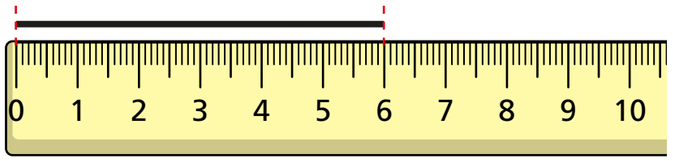

☐ cm ☐ mm

b)

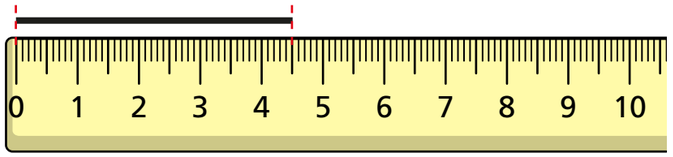

☐ cm ☐ mm

c)

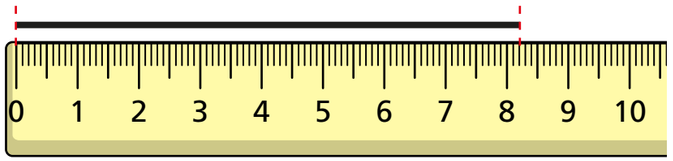

☐ cm ☐ mm

d)

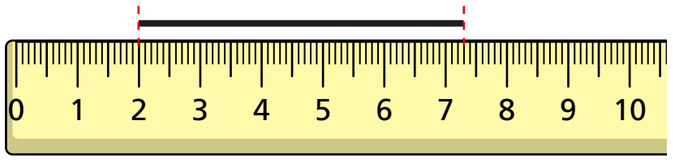

☐ cm ☐ mm

2 Complete the conversion.

1 cm = ☐ mm

3

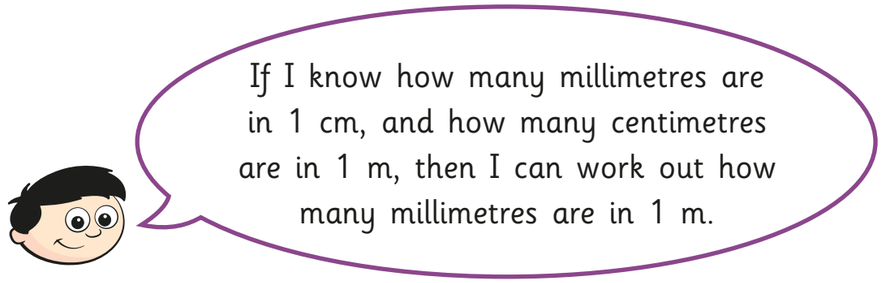

Dexter is converting units of measure.

Complete Dexter's workings to show that he is correct.

1 m = ☐ cm

1 cm = ☐ mm

so, 1 m = ☐ mm

What other conversions could you work out using Dexter's method?

4 Complete the conversions.

a) 15 cm = ☐ mm

b) 12 m = ☐ cm

c) 16.5 m = ☐ cm

d) ☐ mm = 165 cm

e) ☐ cm = 0.2 m

f) 4.65 m = ☐ cm

g) 52,000 mm = ☐ cm

h) 52,000 mm = ☐ m

© White Rose Maths 2020

5 Mo and Rosie are measuring the length of the playground.

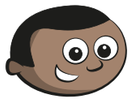

Mo: I'm going to measure it in metres.

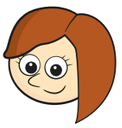

Rosie: I'm going to measure it in centimetres.

a) Whose unit of measure is more appropriate? _____

Explain your answer.

b) Rosie has measured the length of the playground as 563 cm.

What answer will Mo get in metres? ☐ m

6 Eva and Amir are measuring the length of a paper clip.

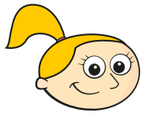

Eva: I'm going to measure it in millimetres.

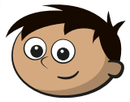

Amir: I'm going to measure it in centimetres.

a) Whose unit of measure is more appropriate? _____

Explain your answer.

b) Amir has measured the length of the paper clip as 0.8 cm.

What answer will Eva get in millimetres? ☐ mm

7 The table shows the heights of four sunflowers.

Sunflower	A	B	C	D
Height	0.86 m	91 cm	640 mm	72 cm

Put the sunflowers in order, starting with the shortest.

_____

8

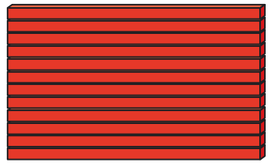

The depth of a plank is 15 mm.

12 of the planks are stacked on top of each other.

What is the depth of the stack of planks?

Give your answer in centimetres.

☐ cm

9 Dexter is 146 cm tall.

Annie is 0.27 m shorter than Dexter.

How tall is Annie?

Give your answer in metres.

☐ m

10

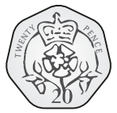

The thickness of a 20p coin is 2 mm.

Tommy stacks £4 worth of 20p coins on top of each other.

How tall is the stack of coins?

Give your answer in centimetres.

☐ cm

© White Rose Maths 2020